Finding Half and Quarter

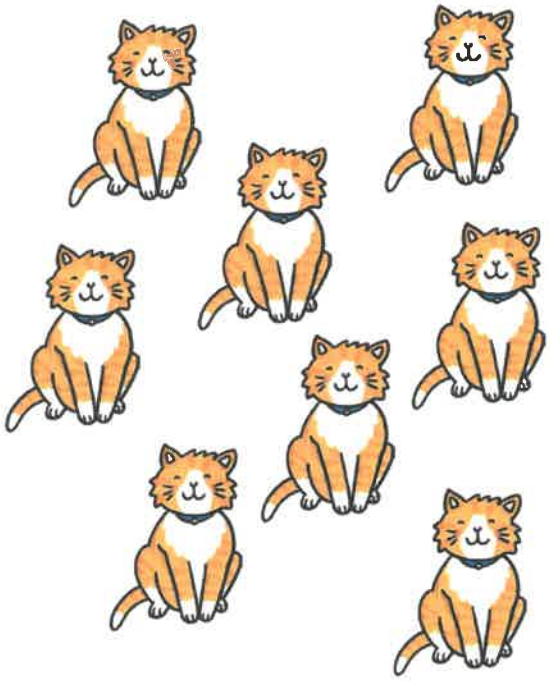

Circle $\frac{1}{4}$ of the cats.

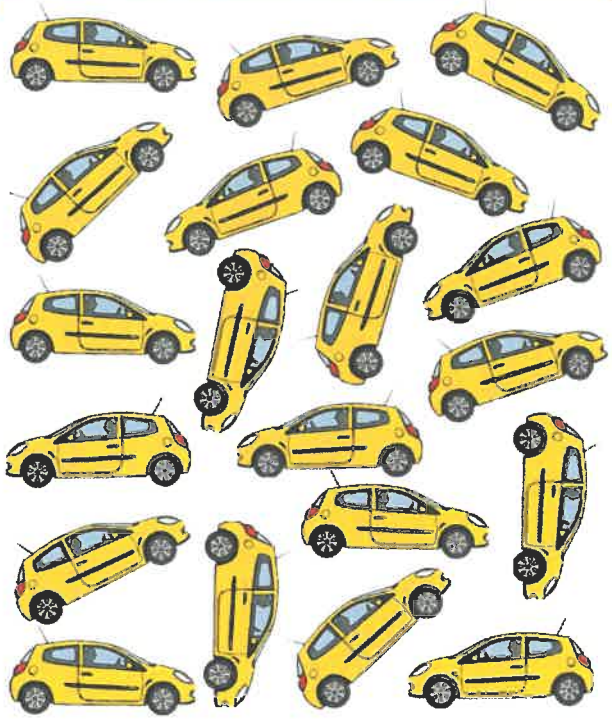

Circle $\frac{1}{4}$ of the cars.

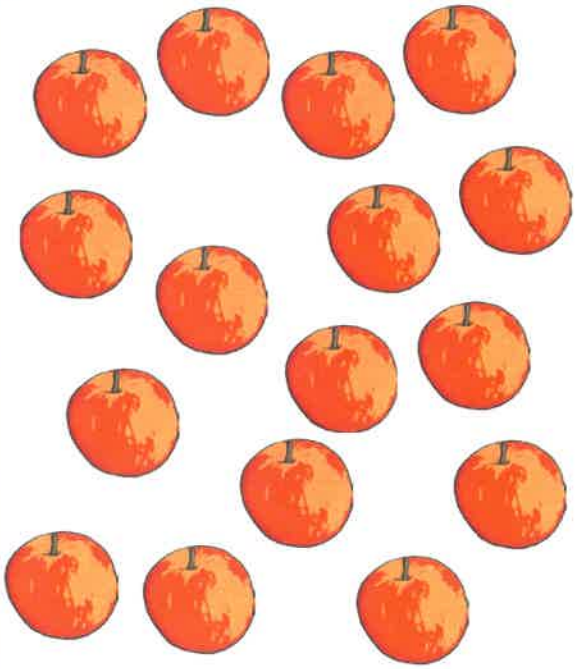

Circle $\frac{1}{4}$ of the apples.

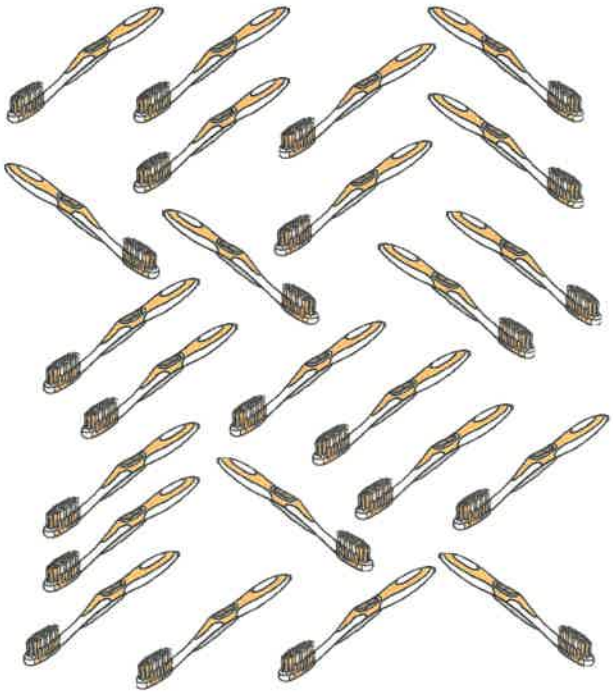

Circle $\frac{1}{4}$ of the toothbrushes.

twinkl.co.uk

Finding Half and Quarter

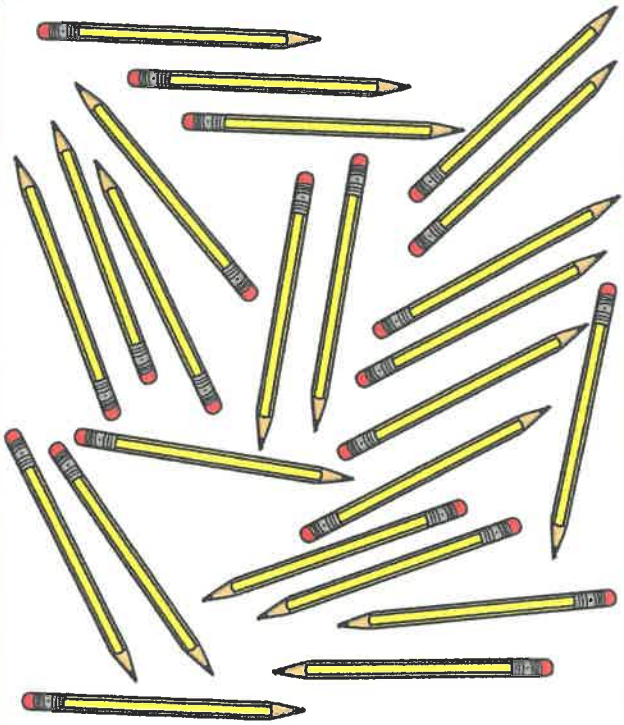

Circle $\frac{1}{4}$ of the pencils.

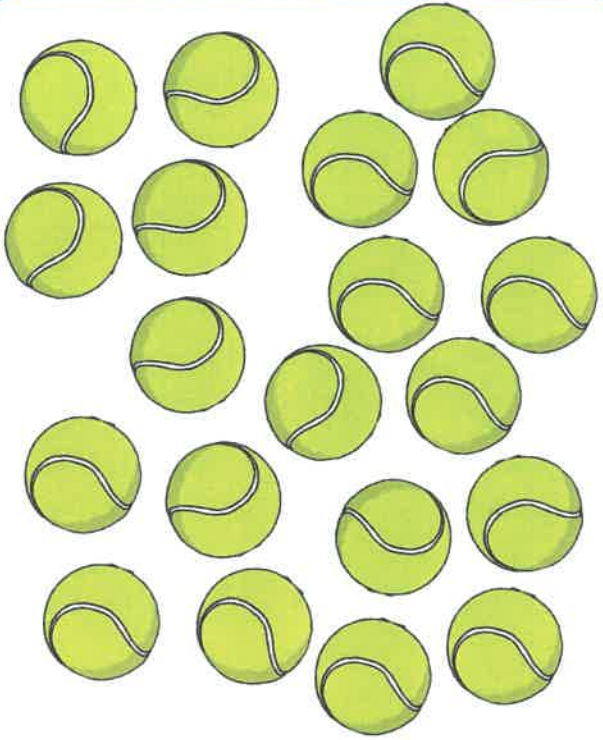

Circle $\frac{1}{2}$ of the tennis balls.

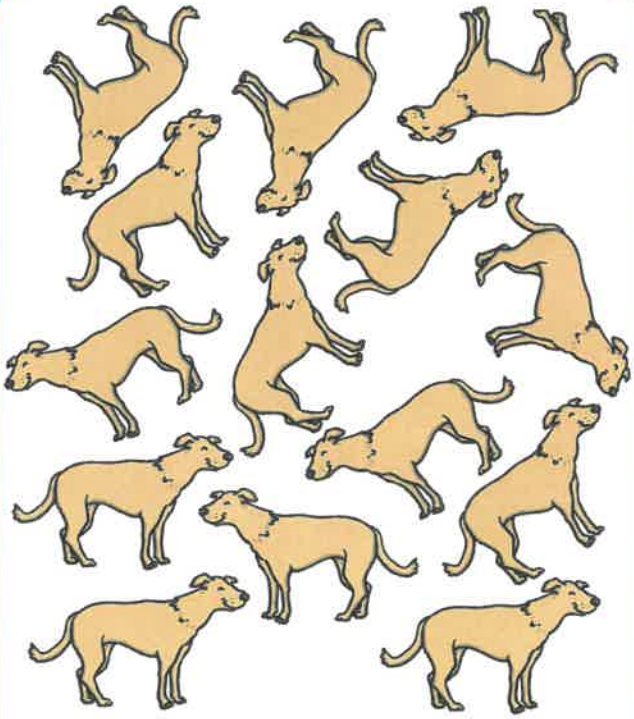

Circle $\frac{1}{2}$ of the dogs.

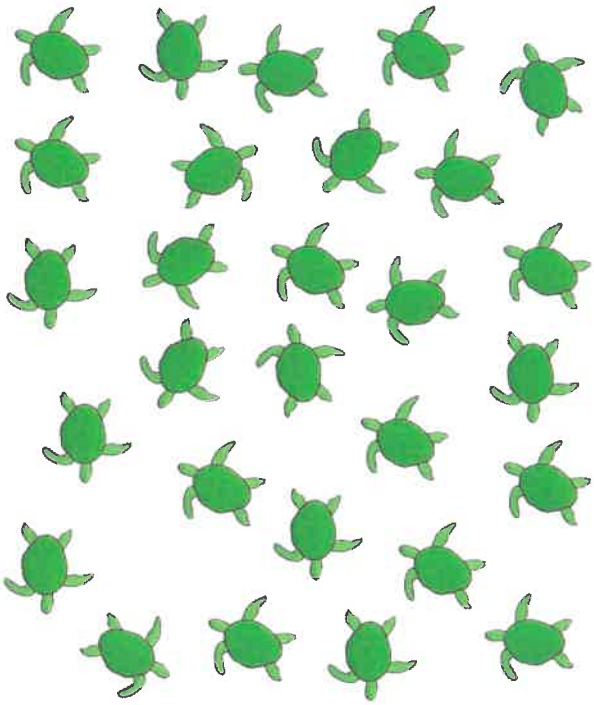

Circle $\frac{1}{4}$ of the turtles.

twinkl.co.uk